Valentine's Candy Count

Chef Solus enjoys a sweet treat on Valentine's Day. Can you help him count just how many teaspoons of sugar is in each treat? Write the answer on the line.

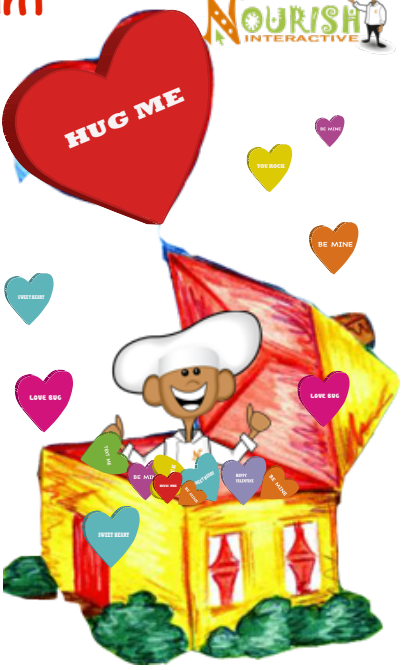

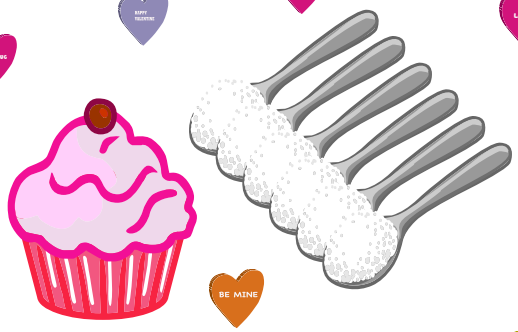

= 6

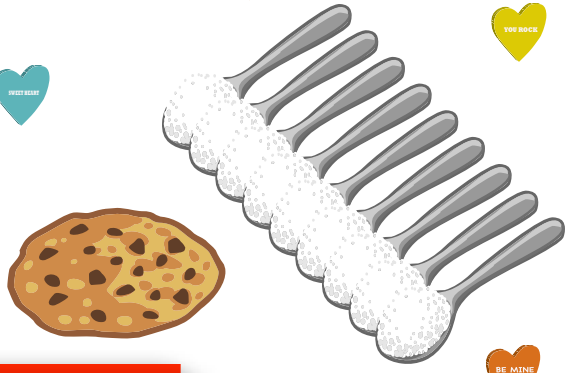

= 9

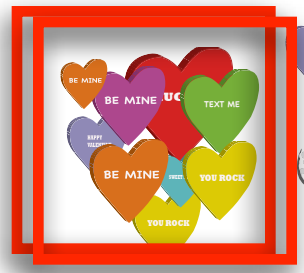

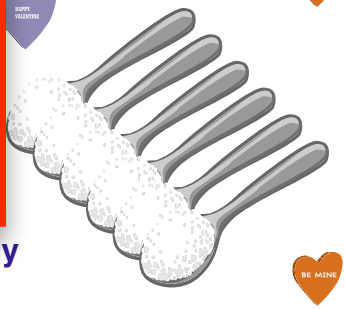

= 6

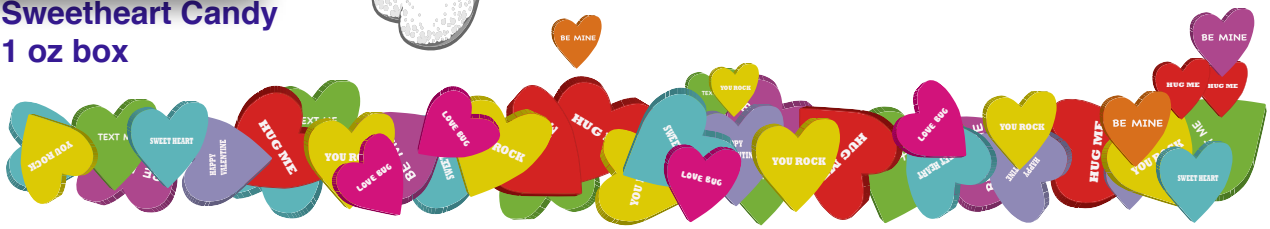

Sweetheart Candy
1 oz box

 Copyright © Nourish Interactive, All Rights Reserved