Valentine's Candy Count

Chef Solus enjoys a sweet treat on Valentine's Day. Can you help him count just how many teaspoons of sugar is in each treat? Write the answer on the line.

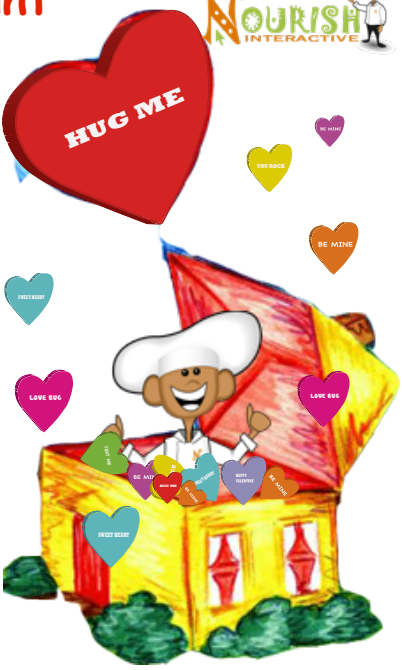

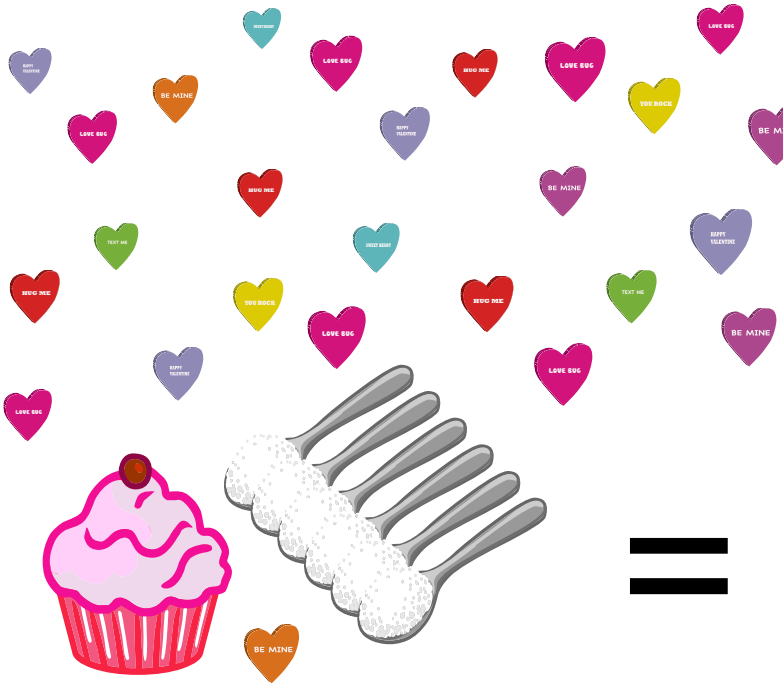

= _____

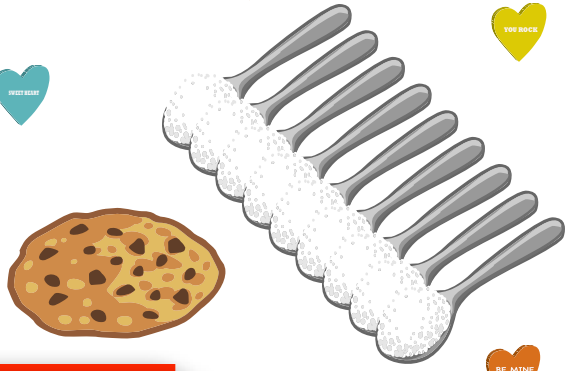

= _____

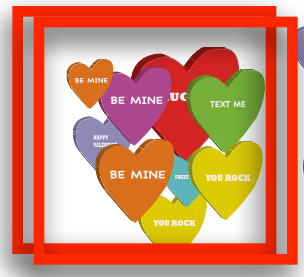

Sweetheart Candy
1 oz box

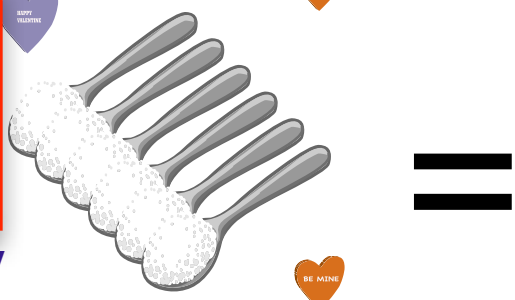

= _____

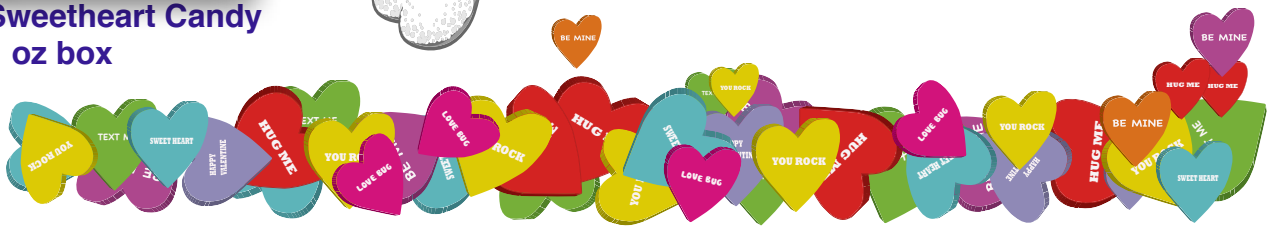

 Copyright © Nourish Interactive, All Rights Reserved